Let's Learn about SHAPES

What are shapes?

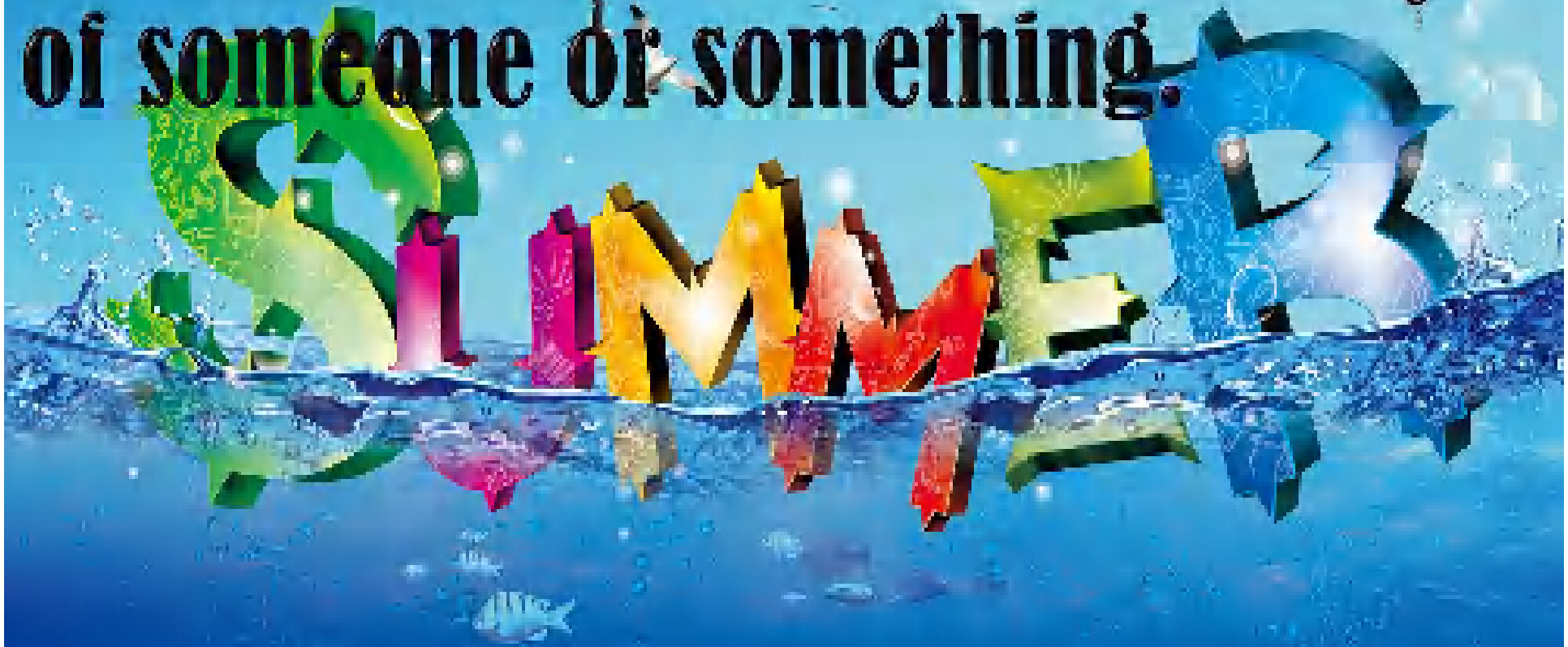

>The external form or appearance of someone or something.

Shapes

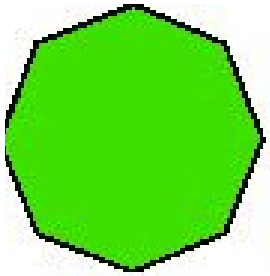
octagon

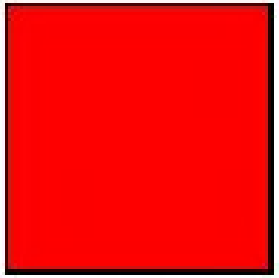
square

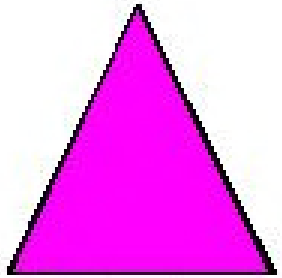
triangle

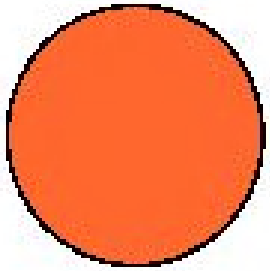
Circle

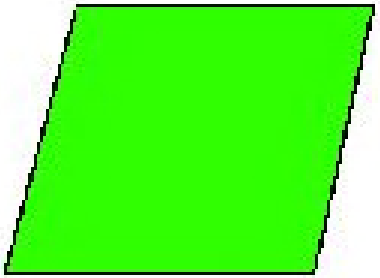
parallelogram

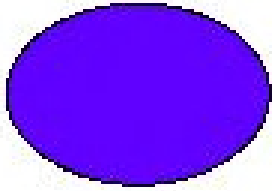
oval

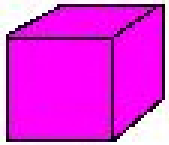
cube

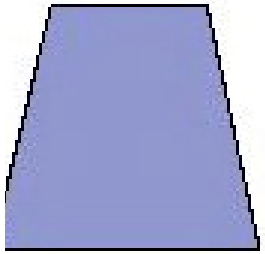
trapezoid

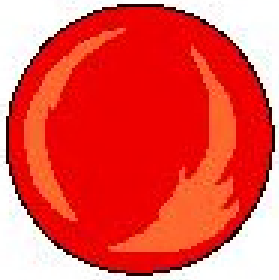
sphere

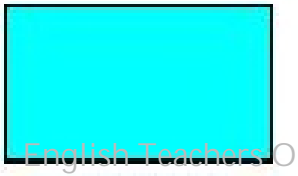
rectangle

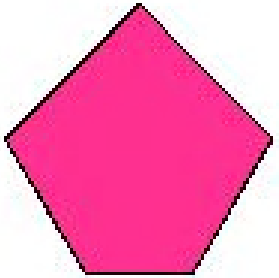
pentagon

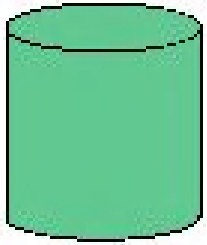
cylinder

English Teachers On Call
http://www.etoc.biz

I. Match Column A to B

Choose the correct name for each shape.

A	B
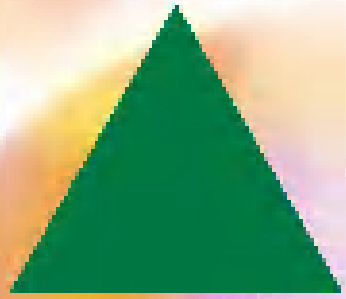	Rectangle
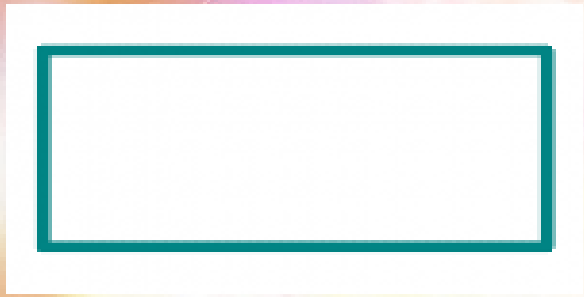	Cylinder
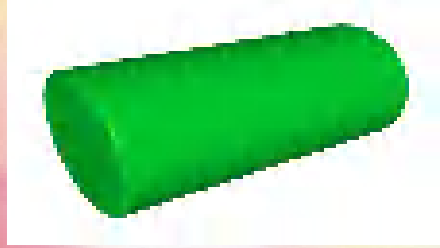	Triangle

A

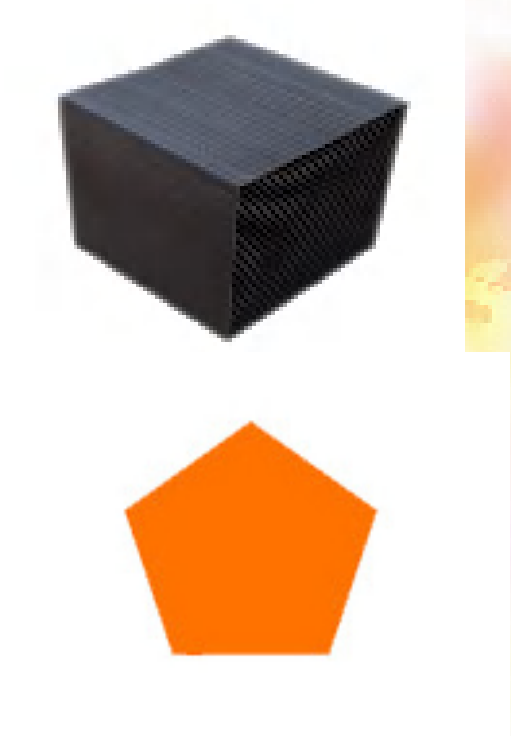

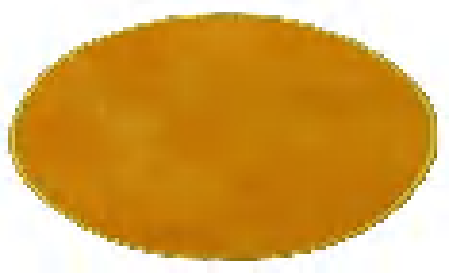

B

Pentagon

Cube

Oval

A

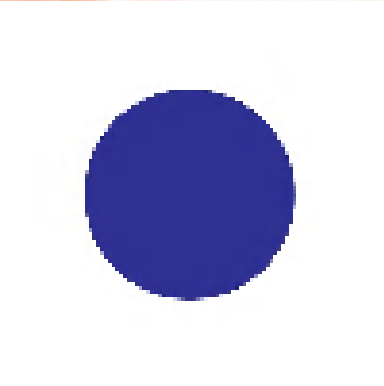

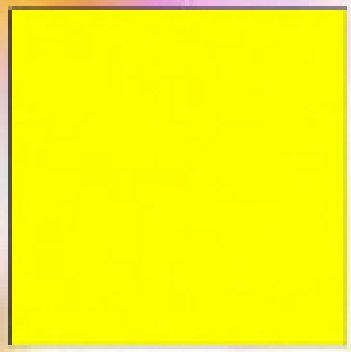

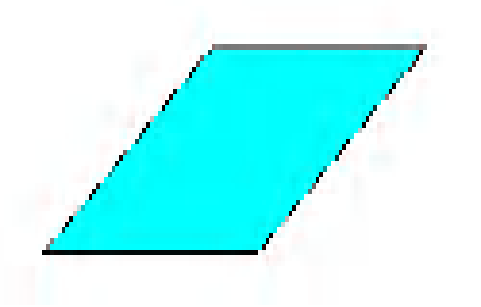

B

Circle

Parallelogram

Square

A

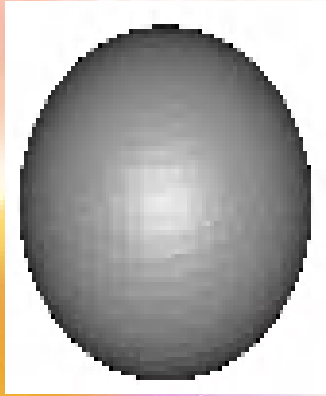

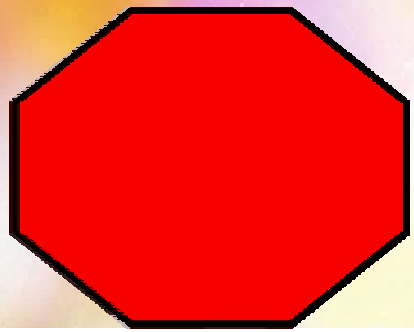

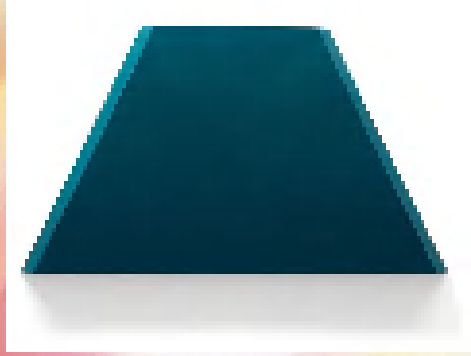

B

Octagon

Trapezoid

Sphere

HORRAY!

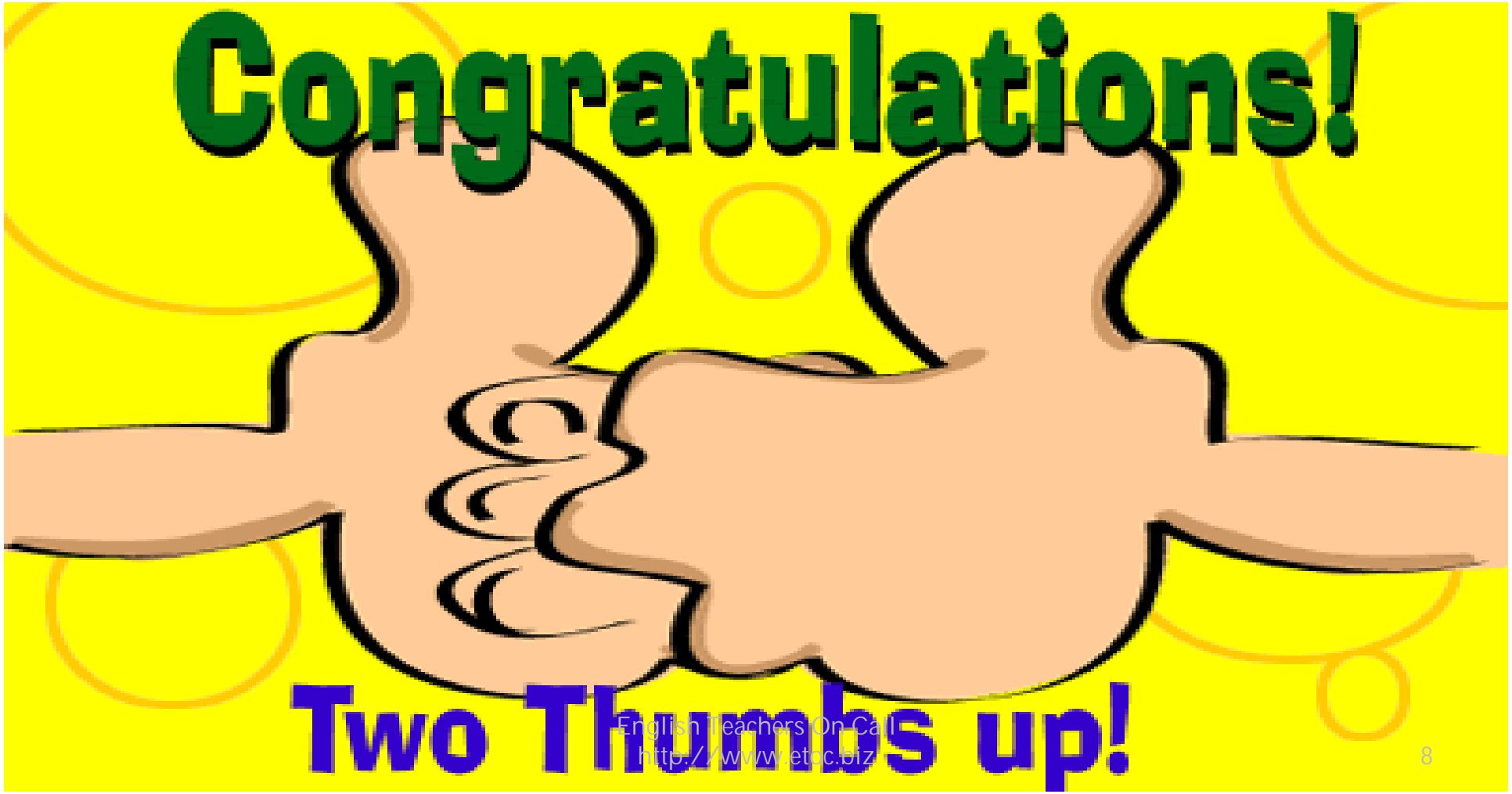

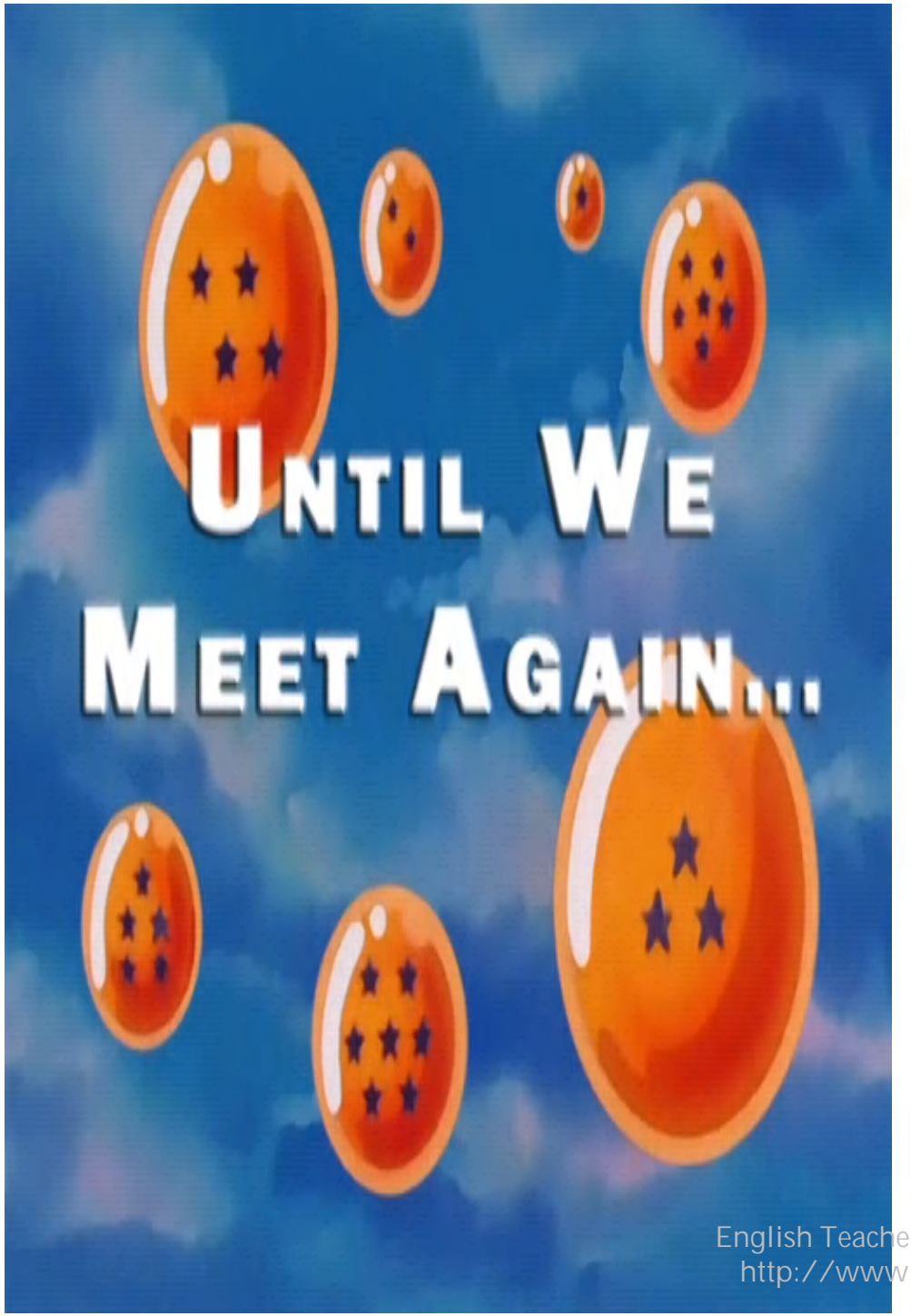
Until We
Meet Again...

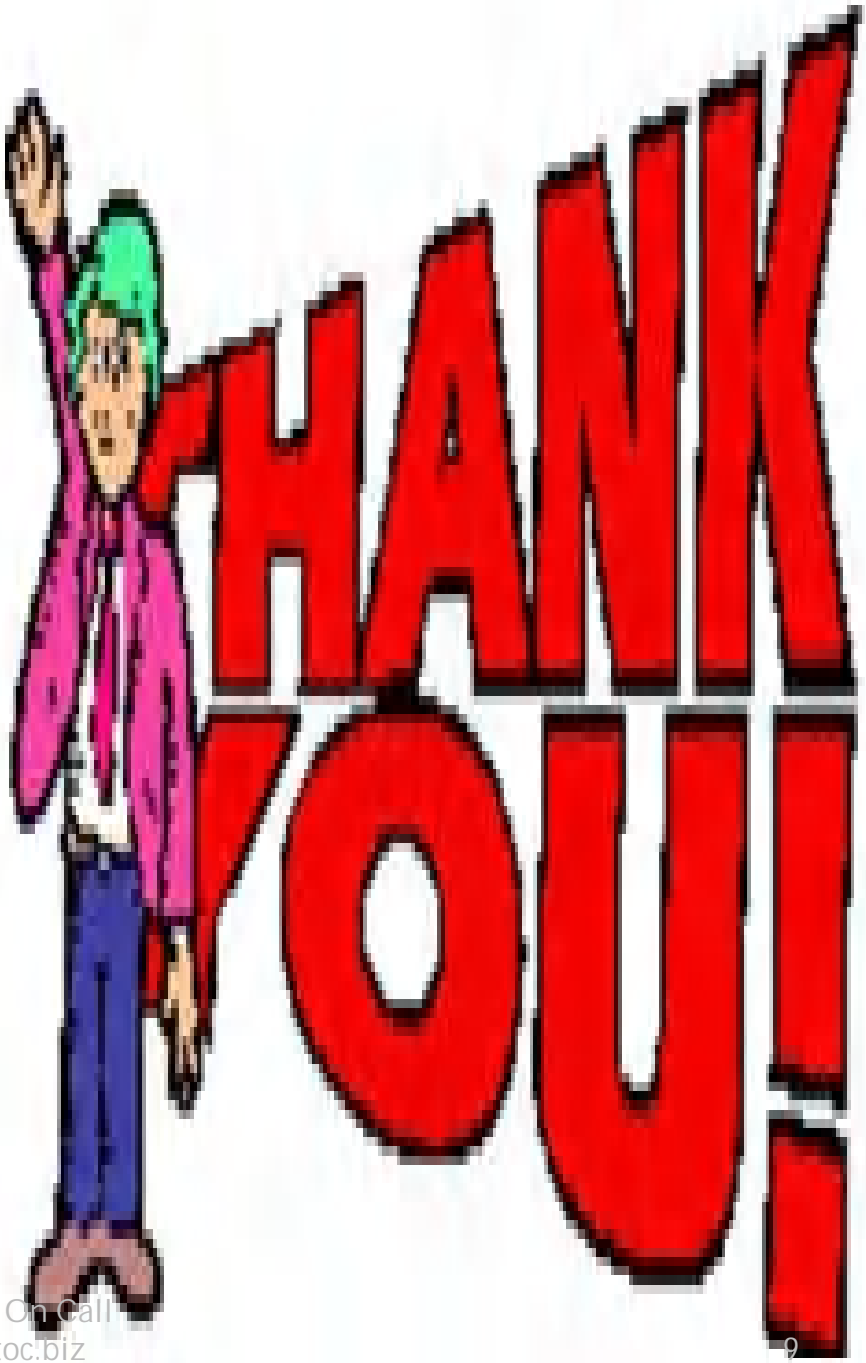
THANK
YOU!